Measuring angles with a protractor

Use a **protractor** to measure the following angles to the nearest degree:

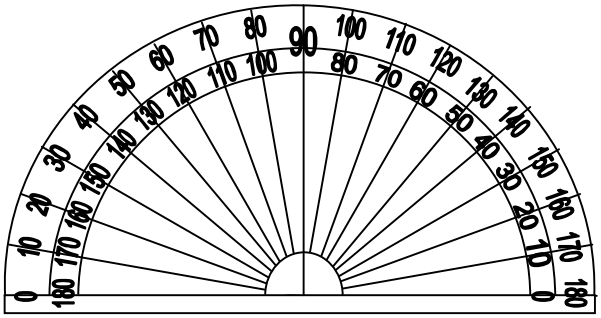

a.

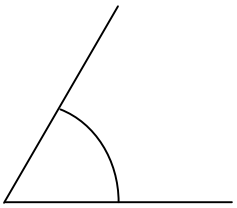

b.

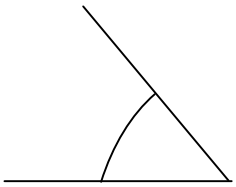

c.

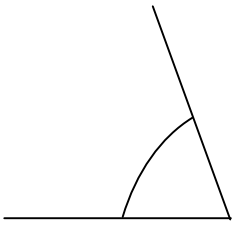

d.

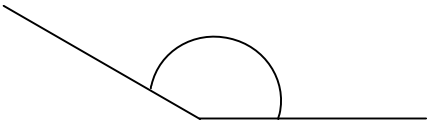

e.

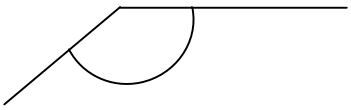

f. Tip: you may want to measure the smaller angle and subtract from a complete turn.

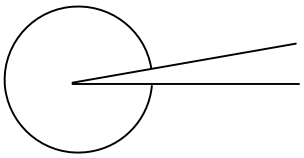

g.

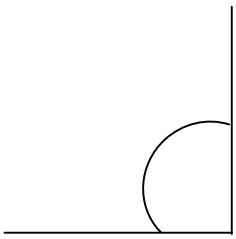

h.

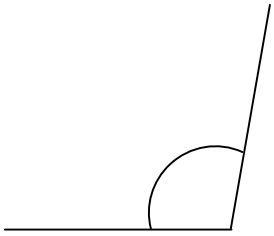

i.

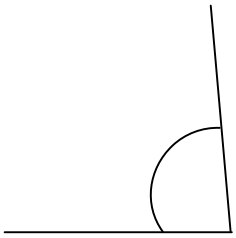

© BBC 2011 BBC