Name _____ Date _____

1. Draw the following numbers using place value disks on the place value charts. Answer the questions below.

a. 132

b. 312

c. 213

d. Which is the greatest number? _____

e. Which is the least number? _____

f. Order the numbers from least to greatest: _____, _____, _____

2. Circle *less than* or *greater than*. Whisper the complete sentence.

a. 97 is less than / greater than 102.	f. 361 is less than / greater than 367.
b. 184 is less than / greater than 159.	g. 705 is less than / greater than 698.
c. 213 is less than / greater than 206.	h. 465 is less than / greater than 456.
d. 299 is less than / greater than 300.	i. 100 + 30 + 8 is less than / greater than 183.
e. 523 is less than / greater than 543.	j. 3 tens and 5 ones is less than / greater than 32.

This work is derived from Eureka Math ™ and licensed by Great Minds. ©2015 -Great Minds. eureka math.org
This file derived from G2-M3-TE-1.3.0-06.2015

BY-NC-SA This work is licensed under a Creative Commons Attribution-NonCommercial-ShareAlike 3.0 Unported License.

3. Write >, <, or =. Whisper the complete number sentences as you work.

   a. 900 ◯ 899

   b. 267 ◯ 269

   c. 537 ◯ 527

   d. 419 ◯ 491

   e. 908 ◯ nine hundred eighty

   f. 130 ◯ 80 + 40

   g. Two hundred seventy-one ◯ 70 + 200 + 1

   h. 500 + 40 ◯ 504

   i. 10 tens ◯ 101

   j. 4 tens 2 ones ◯ 30 + 12

   k. 36 – 10 ◯ 2 tens 5 ones

4. Noah and Charlie have a problem.

   Noah thinks 42 tens is <u>less than</u> 390.

   Charlie thinks 42 tens is <u>greater than</u> 390.

   Who is correct? Explain your thinking below.

This work is derived from Eureka Math ™ and licensed by Great Minds. ©2015 -Great Minds. eureka math.org
This file derived from G2-M3-TE-1.3.0-06.2015

This work is licensed under a Creative Commons Attribution-NonCommercial-ShareAlike 3.0 Unported License.